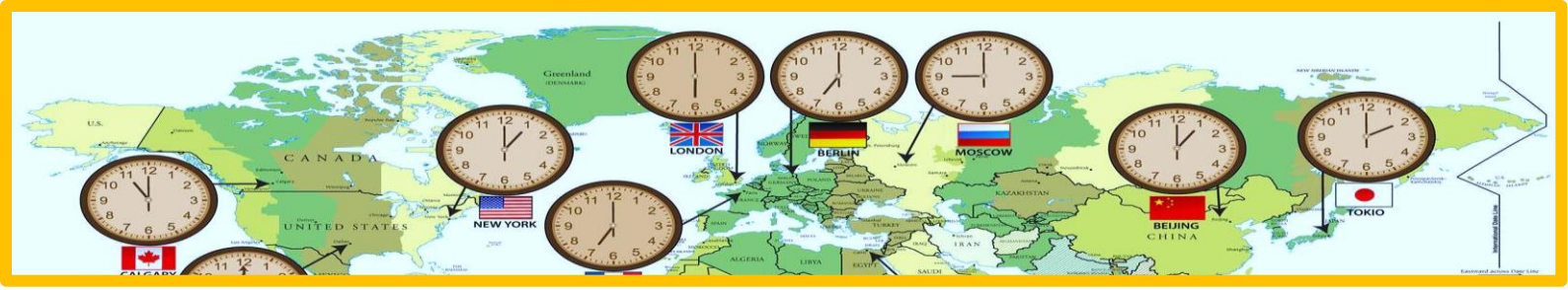

Klokkijken

1. *Hieronder staan verschillende klokken. Hoe laat is het? Schrijf het onder de klok.*

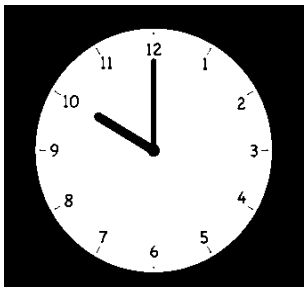

_____

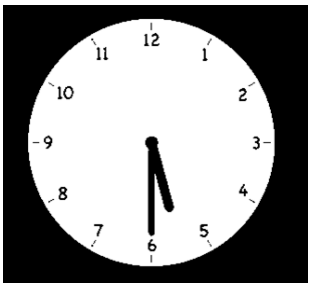

_____

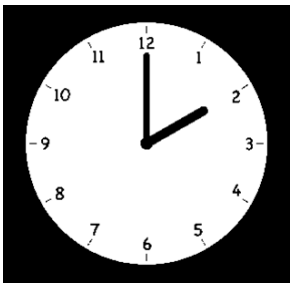

_____

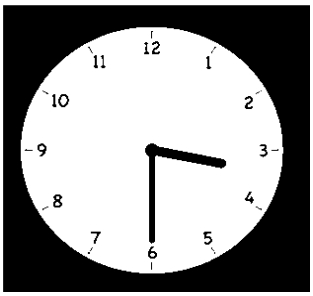

_____

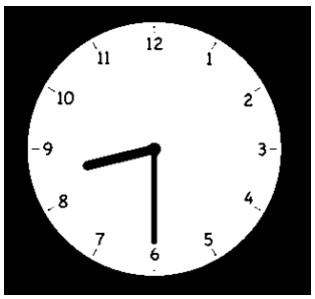

_____

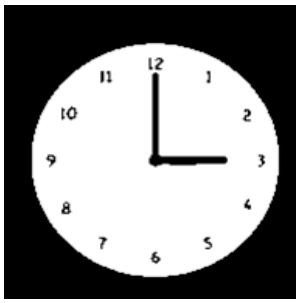

_____

2.

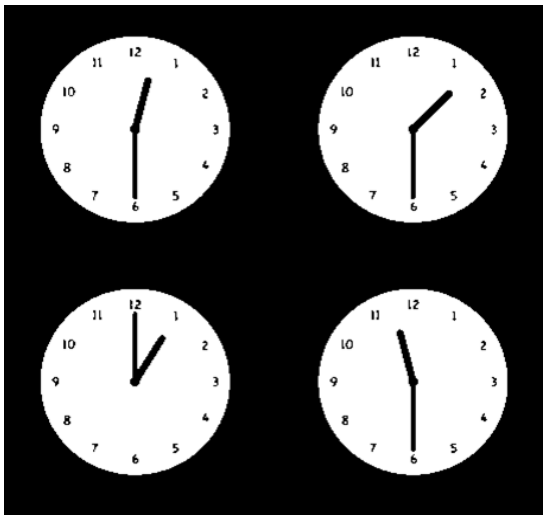

Op welke klok zie je de tijd die gevraagd wordt?

Het is half 2.

Op klok nummer _____ is het half 2.

@klasvanjuffleur

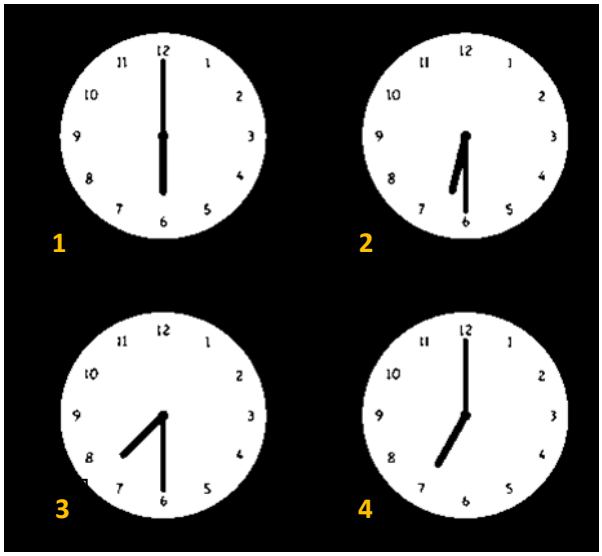

Het is 7 uur

Op klok nummer ____ is het 7 uur.

3. Teken de wijzers in de klok.

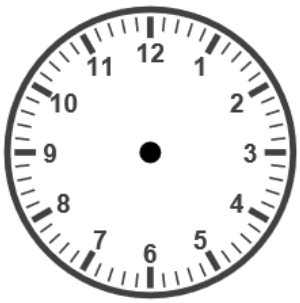

tien uur

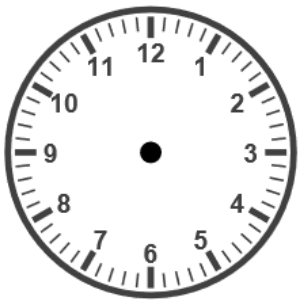

zes uur

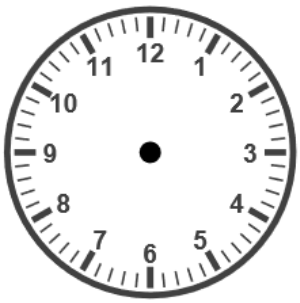

zeven uur

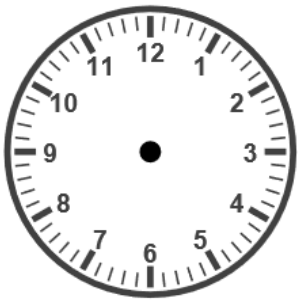

drie uur

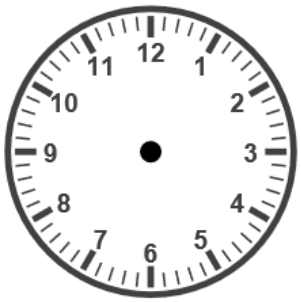

negen uur

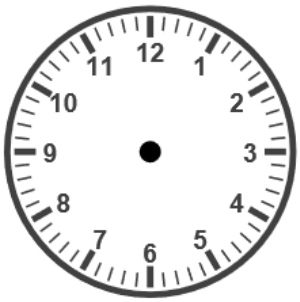

een uur

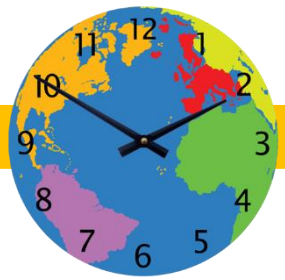